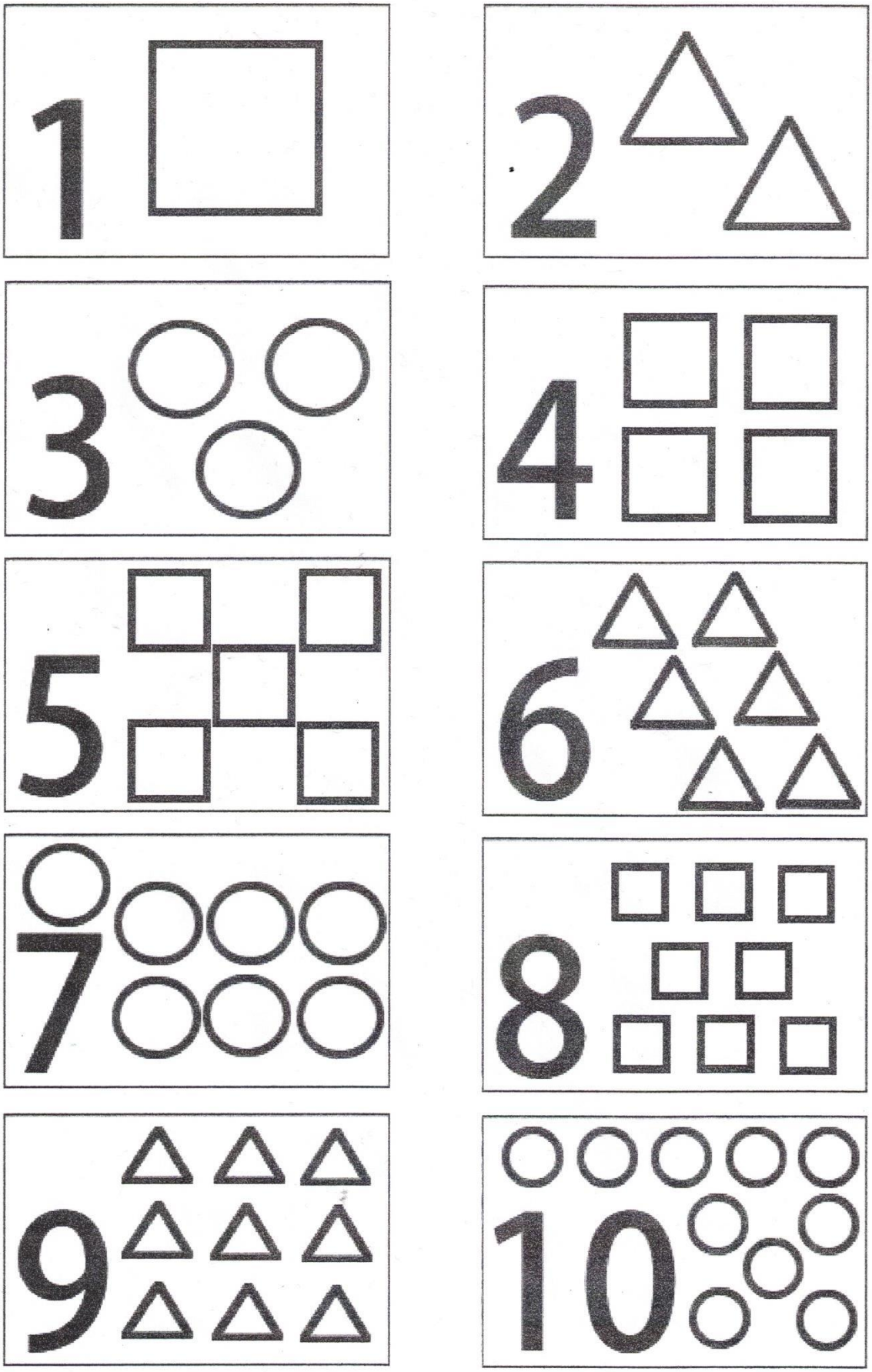

Zoznamujeme sa s číslicami. Koľko je obrazcov v okienkach?

autori: © ABC Materská škola www.abcmaterskaskola.sk

GEOMETRIA A MERANIE

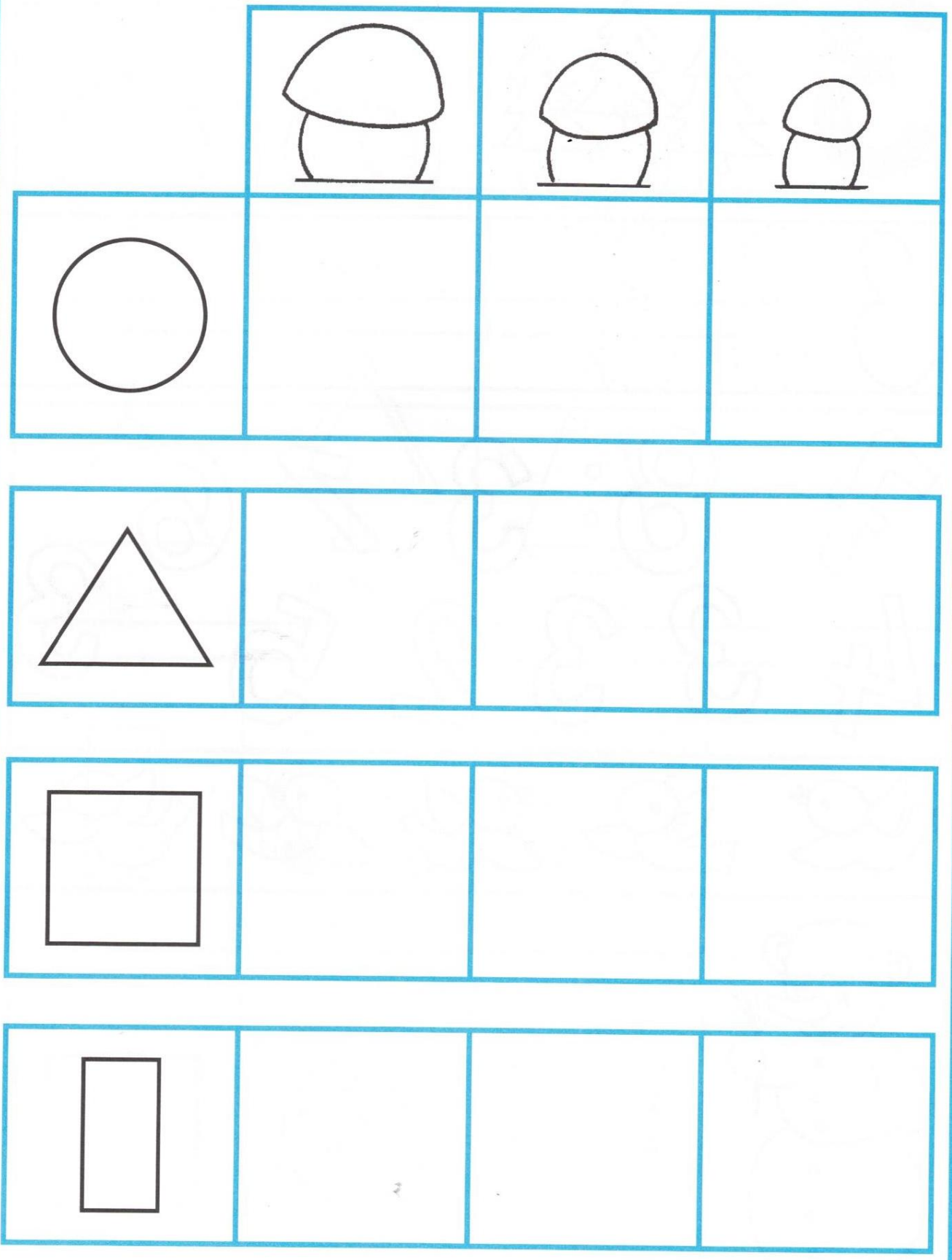

Dieťa usporiadava podľa veľkosti určeného rozmeru 3 objekty.

Nakresli geometrické tvary podľa veľkosti - VEĽKÝ, MENŠÍ, NAJMENŠÍ. Dospelý zadáva otázky ako napr.: Koľko strán má štvorec? Podľa čoho poznáš kruh? a pod.

LOGIKA

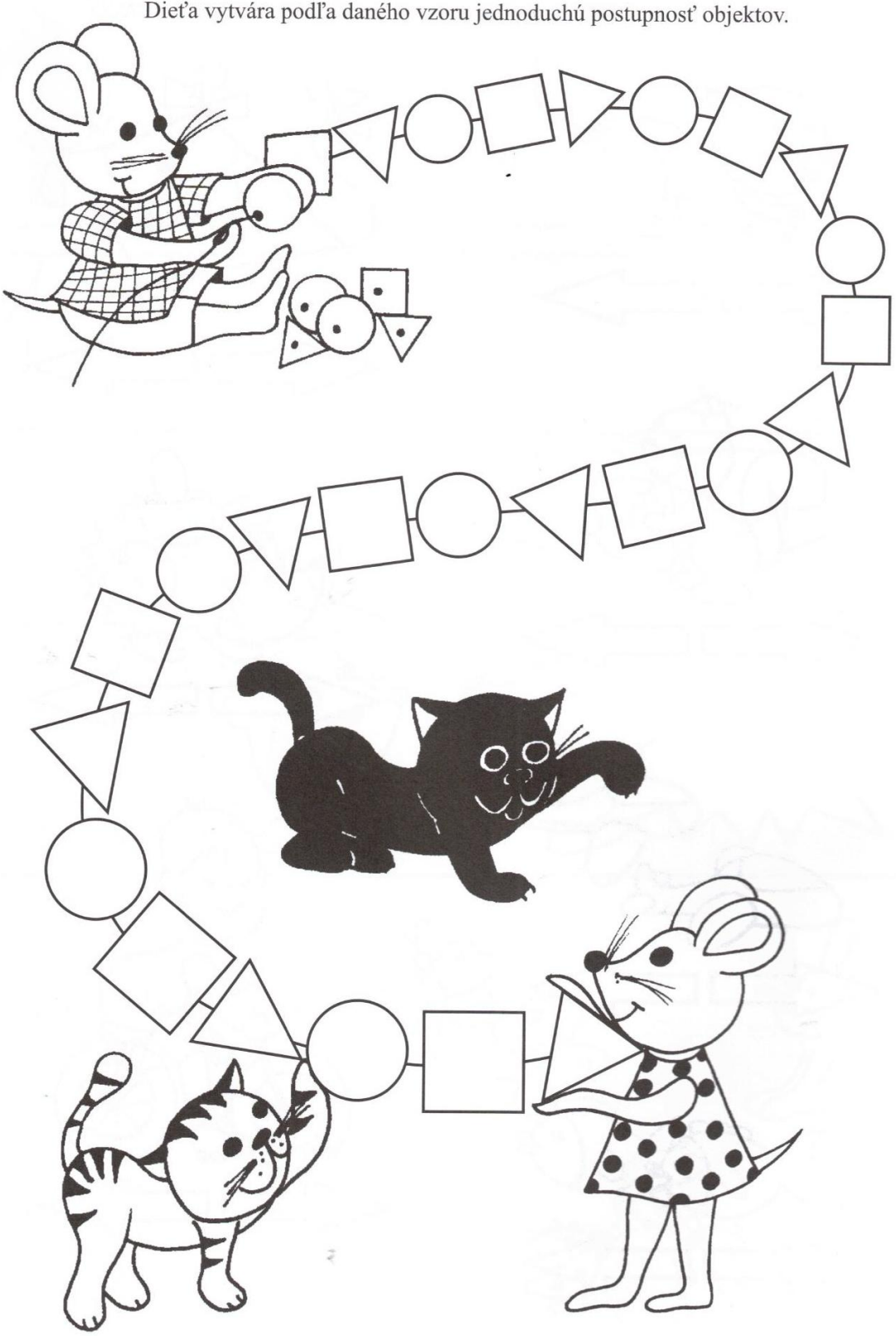

Dieťa vytvára podľa daného vzoru jednoduchú postupnosť objektov.

Pomôž myškám ponavliekať korále. Vyfarbi a pomenuj geometrické tvary: □ - zelená, ○ - červená, △ - modrá.